සියලුම හිමිකම් ඇවිරිණි / All Rights Reserved

වයඹ පළාත් අධ්‍යාපන දෙපාර්තමේන්තුව
Provincial Department of Education - NWP

තෙවන වාර පරීක්ෂණය - 6 ශ්‍රේණිය - 2019
Third Term Test - Grade 6 - 2019

Name:- ..... **Civic Education** **Time: 02 hours**

- **Answer all the questions.**

part I

- **Select the correct answer for the questions (1) to (5) and write it in the blank.**

(comprenenensively/ fashions / built / customs / standards)

(01) Man made objects in the natural environment belong to ..... environment.

(02) The things we should follow and shouldn't follow are called .....

(03) Use culturally inappropriate ..... is a bad conduct in the society.

(04) Active listening means listen attentively and .....

(05) The social ..... that have existed from the past are called traditions.

- **If the statements from (6) to (10) are correct, Put a tick (✓), if incorrect put a cross (✗) in the brackets.**

(06) As a result of traditions and rules which are related to the various stages of life, the well-being of both person and society is occured. ( )

(07) The usage of resources is going down day by day due to the increasement of population and complexity of social needs. ( )

(08) The mineral resources like coal, tin, iron get depleted and they recover in a short period of time. ( )

(09) Both producer and customer are able to be proud of local products and local resources by appreciating them. ( )

(10) The technical knowledge and skills which Sri Lankans possessed of irrigation systems are as powerful as modern technology.

kalvi.lk

- **Underline the correct answer for the questions (11) to (15)**

(11) "Father of free education" is the term which is used for

(1) Mr. T. B. Jaya (2) Mr. C. W. W. Kannangara
(3) Mr. Senaka Bibile (4) Mr. S. W. R. D. Bandaranayake

(12) Select the answer which has only good qualities of a person.

(1) Selfishness, suspicion, logalty
(2) aggressiveness, lying, simplicity
(3) Speaking pleasant words, kindness, truthfulness
(4) anger, patience, jealousy.

(13) What is a favourable feature from the following, which is occured due to planning and organization.

(1) Decreasing self-confidence (2) Increasing problems.
(3) Mentral stress (4) Works become easy.

(14) What is a feature that can be seen in an unsystemctic student?

(1) Achieves one's goals. (2) Wins challenges easily
(3) Postponing work (4) Do not neglect essential steps.

(15) What is a feature of public property from the following?

(1) Available to everyone.
(2) Facilities are provided by the government with expecting profit.
(3) Provide only the people those who have an income.
(4) Non concerning on future generation

Education කලාපි අධ්‍යාපන

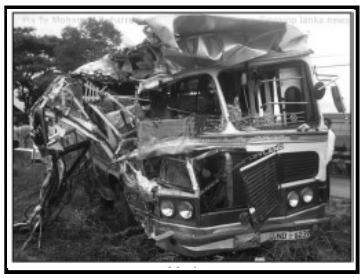

- **Write the answers for the questions (16) to (20) using the given picture.**

A.

(16) Identify the situation given in picture A well and write two reasons for that kind of incident.

1. .....
2. .....

(17) Write two effects of the incident which is given in the picture A

1. .....
2. .....

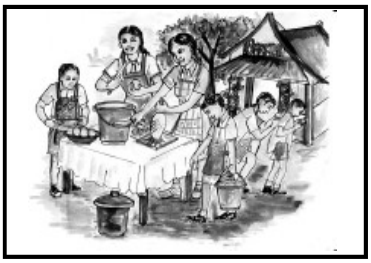

B.

(18) There is an instance where a student works co-operatively in the school in the picture B. Write two benefits from that kind of situation.

1. .....
2. .....

kalvi.lk

(19) Write two menthods which you use to appreciate others.' talents

1. .....

2. .....

(20) Write two things you feel when you are admired by others.

1. .....

2. .....

(2 × 20 = 40)

Part II

- First question is compulsory.
- Answer five questions including the first question
- පළමු ප්‍රශ්නයට ලකුණු 16ක් ද, අනෙක් ප්‍රශ්නවලට ලකුණු 11 බැගින් ද ලැබේ.

01. (i) Write two situations where the land is used which is a natural resource.

Land

1. .....

2. ..... (02 marks)

(ii) Write two benefits which can be derived through training the human resource

1. .....

2. .....

(02 marks)

(iii)

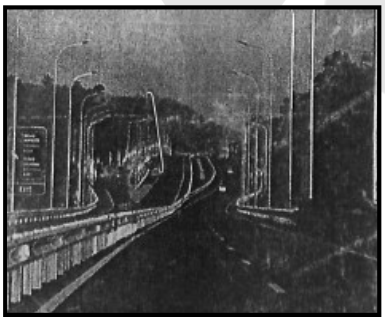

A

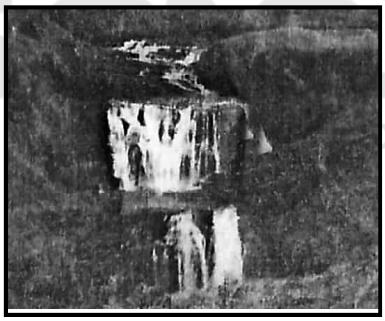

B

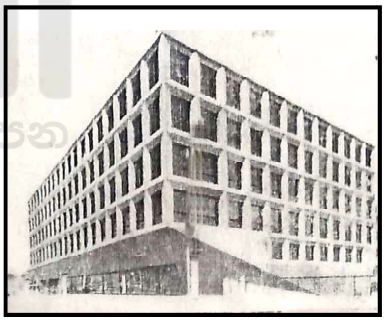

C

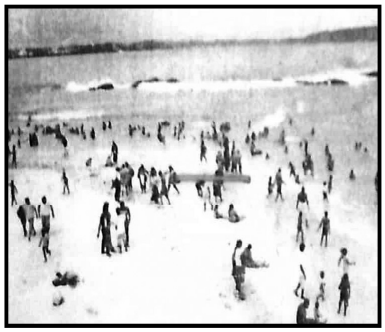

D

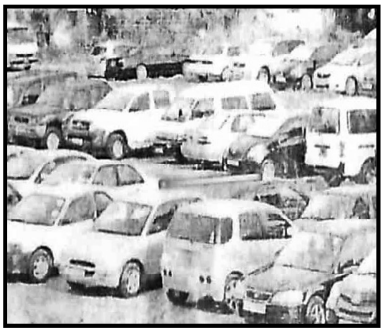

E

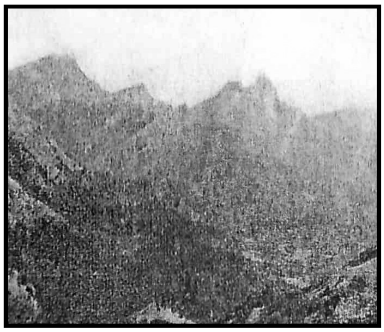

F

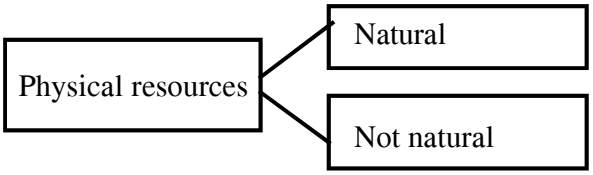

Categorize the above physical resources as follow. Write the English letters on the space.

(06 marks)

kalvi.lk

.....

.....

(06 marks)

(iv) Write three steps that can be taken to conserve physical resources.

1. .....
2. .....
3. ..... (03 marks)

(v) Name three volanteer organizations in your area

1. ..... 2. .....
3. ..... (03 marks)

02.

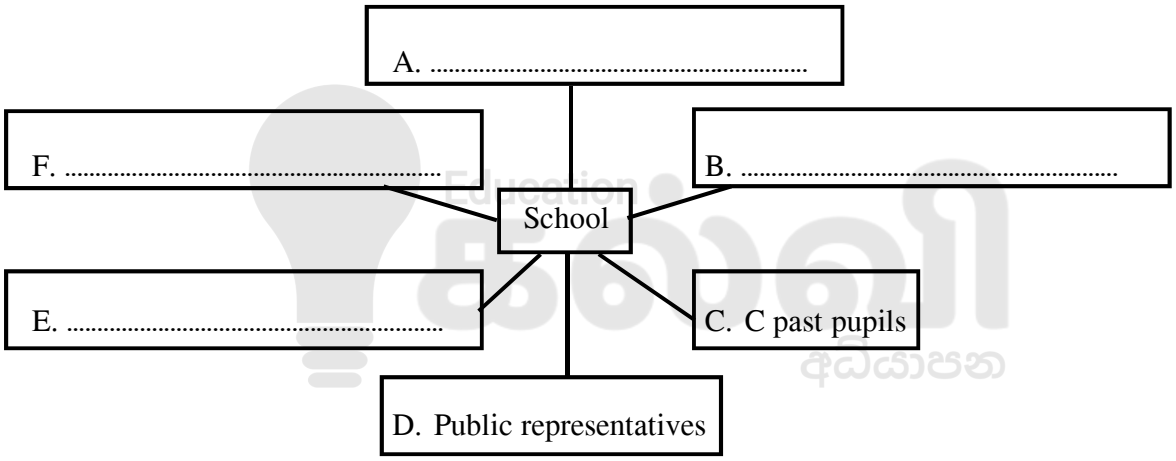

(i) School maintains relationships with different personal groups and communities. The following diagram shows how a school maintains relationships with other external communities. Complete it.

(04 marks)

(ii) School supports for community activities in various occassions. Name three situactions where the school is used for community services.

1. .....
2. .....
3. ..... (03 marks)

(iii) Complete the following table regarding the duties and responsibilities of you as a member of the school

Rights of you	Duties related to those rights.
Being in the school safely	1. ..... 2. .....
Education	1. ..... 2. .....

(04 marks)

kalvi.lk

03.

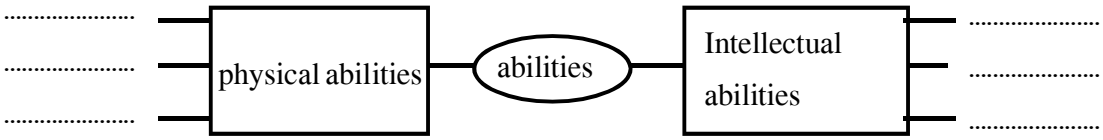

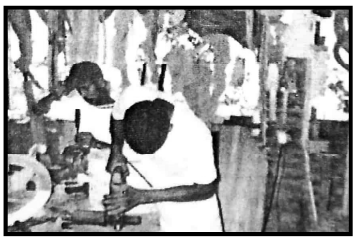

(i) A few human resources who engage in various occupations are in the pictures from (1) to (6). Identify them correctly and complete the following diagram.

(1)

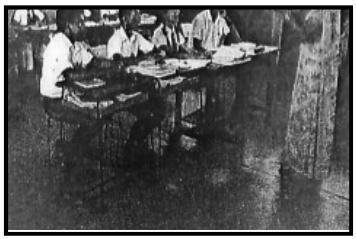
(2)

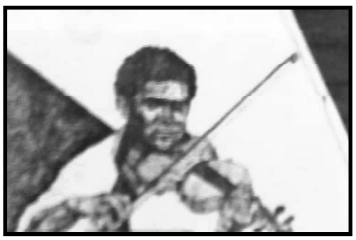
(3)

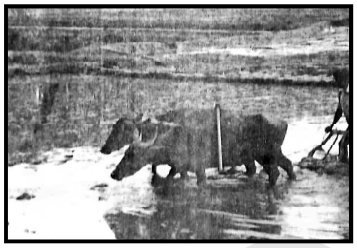
(4)

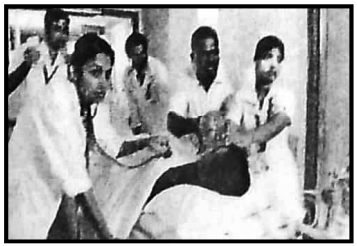
(5)

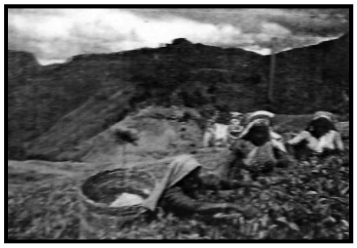
(6)

(03 marks)

(ii)

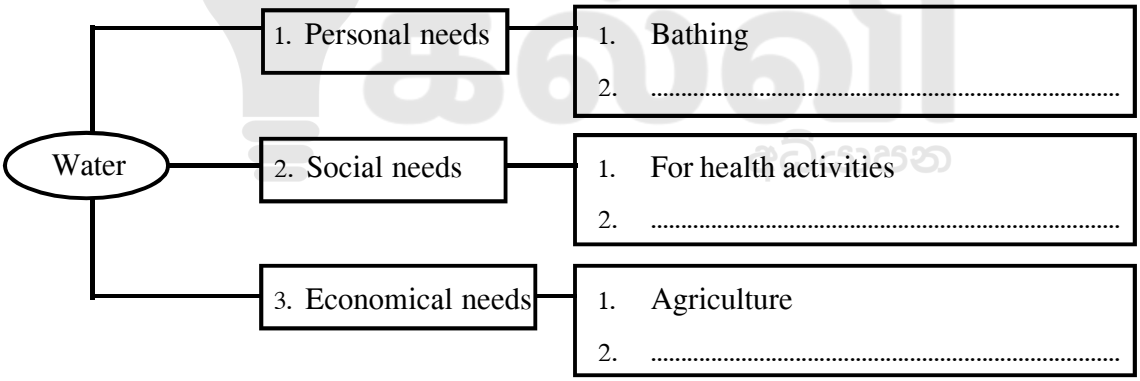

Complete the following diagram using the personal, social and economical needs of water which is as an effective physical resource.

(03 marks)

(iii) The followings are the persons who support us in our day today life and their services. Match them correctly.

A	***B***
Grama Niladhari	1. Acting to minimize crimes in the area
Public Health Inspector	2. Reparing vehicles.
Police officer	3. Sending money orders.
Mechanic	4. Confirmation of the residence of the villagers.
Post Master	5. Aware the public on communicable diseases.

(05 marks)

kalvi.lk

04. ***Kandy/ Nawala/ Kurunegala / Chilaw/ Wariyapola / Madampe / Jaffna***

(i) Select three Municipal council areas from the above cities

Municipal Councils

1. .....
2. .....
3. ..... (03 marks)

(ii)
A. Construction and maintenance of roadways in one's region of operations.
B. Issue of birth certificates.
C. Provision of relief.
D. Disposal of garbage properly.
E. Implementation of trade centres.
F. Issue of Identity cards.
G. Activities regarding payment of pensions.
H. Approval of building construction.

The above are some services done by two institutions complete the table using them.

Services rendered by Divisional Secretariat	***Services rendered by pradeshiya Sabha***
1.	1. .....
2.	2. .....
3.	3. .....
4.	4. .....
5.	5. .....

(08 marks)

05. (i) Mention two occassions where you behave with discipline and decorum as a student who study citizenship education

In the family

1. .....
2. .....

In the society

1. .....
2. ..... (04 marks)

kalvi.lk

(ii) Mention three benefits which you derived by living with a proper discipline and decorum.

1. .....
2. .....
3. ..... (03 marks)

(iii) Complete the following table using goods and bads which are in the society.

Goods in society	***Results of it***	***Bads in society***	***Bad results of it***
Reading books	....	Using drugs	....
Associating good friends	....	Using unsuitable foods	....

(04 marks)

06. (i) Complete the following diagrams using the qualities which you should posse as a good citizen and the results of those qualities

A. Using polite language
- Increasing friends
- .....

B. .....
- Saving resources for future generation for their needs
- Minimizing the harms of the environment

C. Respecting traditions and rules
- .....
- Minimizing conflicts in the society

D. .....
- Ability to provide public services efficiently
- Saving money for reparing and maintenance.

(04 marks)

kalvi.lk

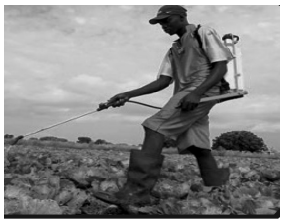
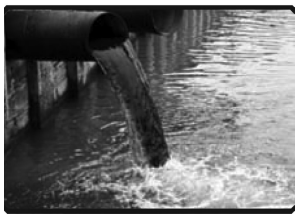
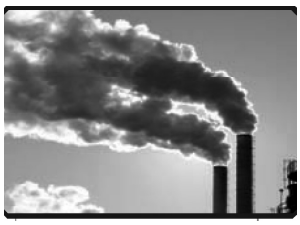
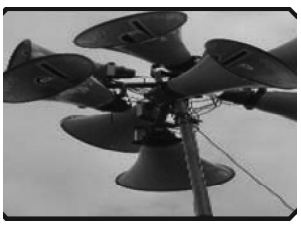

A. B. C. D.

(ii) Above A, B, C and D pictures show the activities which affect for environmental pollution. Name the environment part which is polluted due to those activities

A. ..... B. .....

C. ..... D. .....

(04 marks)

(iii) mention three benefits of using local products and local resources as a Sri Lankan

1. .....
2. .....
3. ..... (03 marks)

07. Complete the puzzele using the clues

A Cross

5. Collecting these things is a good hobby in the society.
6. Should stand like this when the school anthem is singing.
8. This is occured by acting according to social standards
10. These are not decaged when they are mixed with soil.
11. The place where knowledge is stored in a school.

Down

1. One's own weaknesses are exhibited by telling these things.
2. A world heritage which shows the ancient pride.
3. Ambalangoda is famous for producing this which is a local product.
4. A good quality of a person.
7. A volunteer organization of your area.
9. A local food.

			⑧		④ S				① l			e		
														⑦ f
② S		⑤ S			m									
									S					
												③		
					i						⑥ e			e
r												s		
					i				r					
			⑨ P											
a		⑩ P				t				e				
			s											

kalvi.lk

ONLINE CLASSES - 2025

May NEW ADMISSIONS

2ம் தவணை வகுப்புகள்

தரம் 6 முதல் O/L வரை

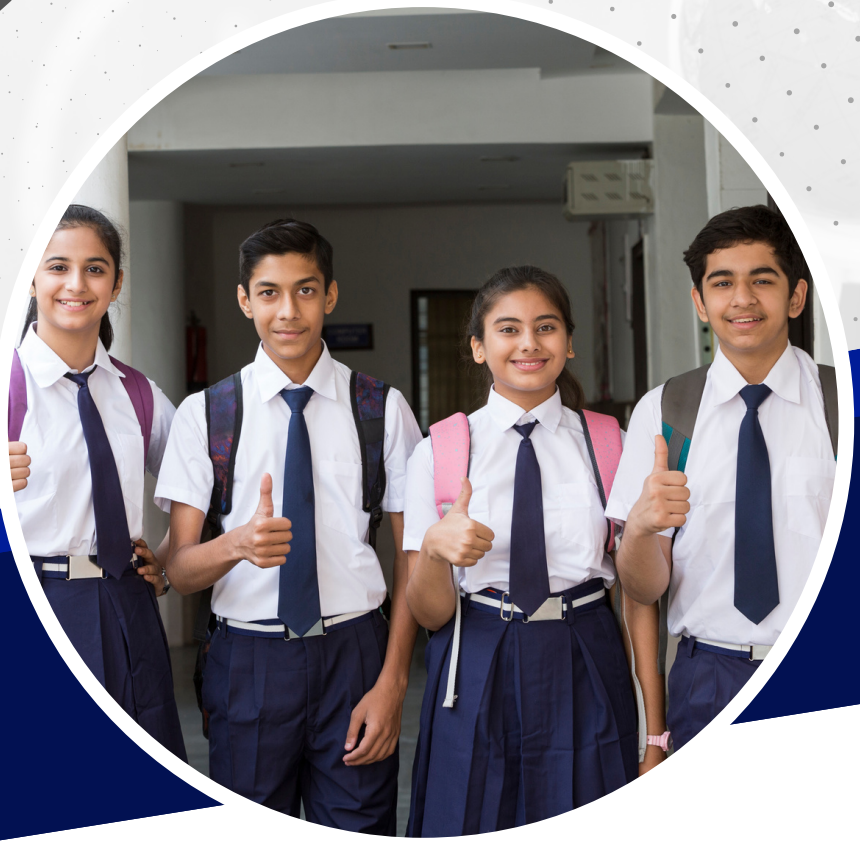

அனைத்து பாடங்களும் ஒரே கல்வி நிறுவனத்தின் கீழ் ...

இலங்கையின் எப்பாகத்திலிருந்தும் ZOOM APP மூலம் எமது வகுப்புகளில் இணைந்து கொள்ள முடியும்.

JOIN NOW

WWW.KALVI.LK

075 287 1457