Minuwangoda Education Zone

Second Term Test - 2018

Geography | **Grade 07** | **Time : 02 hours**

Part I

❖ **Underline the most suitable answer.**

1. The length of equatorial diameter is about,
   i. 12757km
   ii. 4500 million km
   iii. 12714 km
   iv. 39943 km
2. The area of surface of earth is about …….. million km
   i. 65610
   ii. 510
   iii. 12757
   iv. 550
3. Sahara desert is located in,
   i. Continent of Asia
   ii. Continent of Africa
   iii. Continent of South America
   iv. Continent of Antartica
4. The absolute location (Specific location) of Sri Lanka,
   i. Between 5.55 - 9.55 nothern latitudes and 79.42 - 81.53 eastern longitudes.
   ii. Between 5.55 - 9.51 nothern latitudes and 79.42 - 81.55 eastern longitudes.
   iii. Between 5.54 - 9.51 nothern latitudes and 79.42 - 81.52 eastrn longitudes.
   iv. Between 5.55 - 9.52 nothern latitudes and 79.42 - 81.54 eastern longitudes.
5. What is the sea which is not located in Pacific ocean.
   i. Sea of Japan
   ii. Sea of China
   iii. Kotths sea
   iv. North sea

❖ **Fill in the blanks using correct words.**

6. The length between two points Dondra and Pedro is about ……km (432 / 224 / 510)
7. The area above 300m called ……. (Central hills / Coastal plain / Intermediate plain)
8. …… rain receives to Sri Lanka during May, June and July. (North east monsoon / South west monsoon / Cyclones)
9. …….. is the South Asian country with life expectancy about 75.1 at 2012 (Maldives / Buthan / Sri Lanka)
10. ……. is not effected to develop education in Sri Lanka. (Increase the literacy / develop good attitudes / develop life expectancy)

kalvi.lk

❖ **Mark (✓) or (X) in given cages.**

11. Colombo the commercial capital and Sri Jayawardanapura Kotte the administrative capital in Sri Lanka are located in wet zone. ( )
12. Kandy plateau is located to the south of Knuckles mountaion. ( )
13. Landscape of wet zone changes very often due to heavy rains, floods and landstides. ( )
14. "Balana gap" is located in Colombo - Kandy main road. ( )
15. Katunayaka, Koggala, Biyagama are free trade zones extablished in wet zone. ( )

❖ **Fill in the blanks using correct words.**

16. Polonnaruwa is a city located in …… zone.
17. The annual average temperature is about …… C^0
18. Destroy the ……. due to break of coralreef and removing sands form coast.
19. Territorial sea limit extends up to ……. nautical miles.
20. The shallow coastal feature that mixes fresh water with marine water is called …….

Part II

Time : 1½ hours

❖ **Question No 1 is compulsory.**

❖ **Answer only 05 questions with first one.**

1.

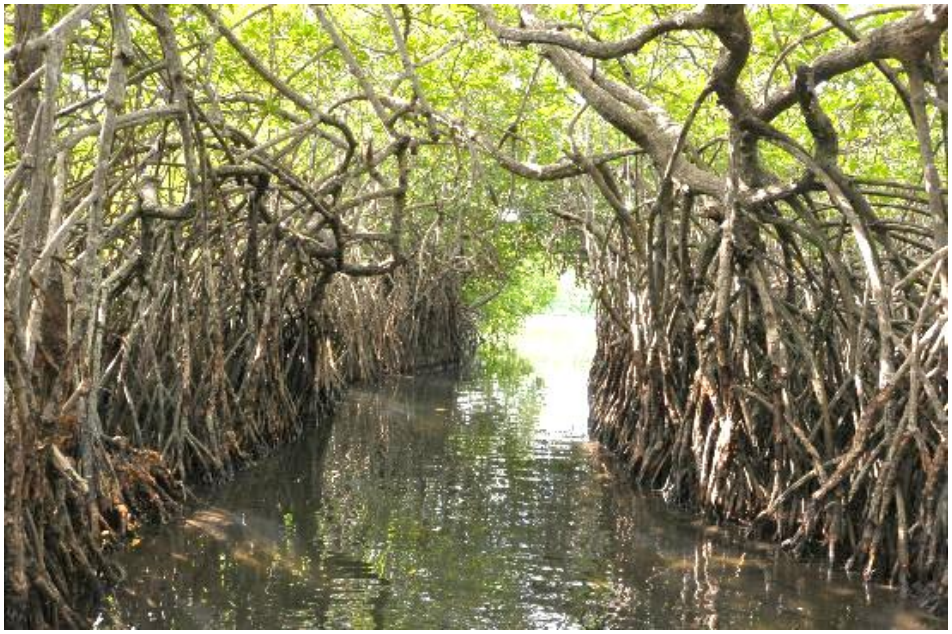

Study the following landscape and answer the following questions.

kalvi.lk

i. What is the landscape indicated by the picture. (2 marks)

ii. Write 02 other landscape features seen in this landscape. (4 marks)

iii. Write 02 human activities that harm to this landscape. (3 marks)

iv. Mark 03 attractive palces on the given Sri Lanka map where this landscape can be seen.(3 marks)

2.

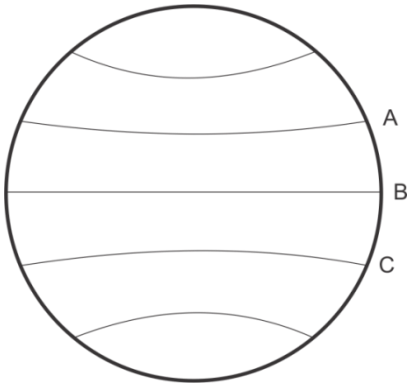

Name the latitudes indicated by A, B and C (3 marks)

i. Explain rotation of earth. (2 marks)

ii. Explain revolution of earth. (2 marks)

iii. "Earth is not a mathematical globe" explain this statement. (5 marks)

3. i. Name the relief zones of Sri Lanka. (3 marks)

ii. (a) Name 03 ways of receiving rains to Sri Lanka. (2 marks)

(b) What is the way of receivng rains to north and eastern parts of the country? (2 marks)

iii. "Cultural heritages are divided in to 2 parts". Name them and explain one of them.

4. i. Write 03 towns located in hill country. (3 marks)

ii. Name 04 mountain ranges located in hill country. (4 marks)

iii. Explain 02 reasons that caused to have a well developed tourism in hill country. (5 marks)

5. i. Name two industrial states and a free trade zone established in wet zone. (3 marks)

ii. Write 04 cities in wet zone important as industrial and service centers. (4 marks)

iii. Name 03 environmental problems occurred due to human activities and list out 04 harmful effects of such problems. (5 marks)

kalvi.lk

6.

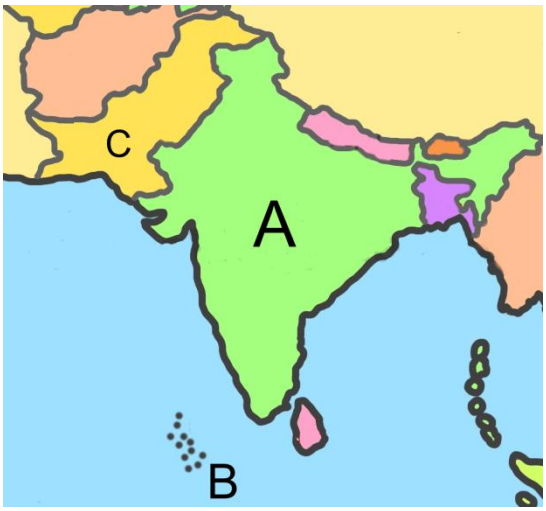

i. Name the South Asian countries indicated by A, B and C. (3 marks)

ii. Name 04 criteria of measuring social and economic development in South Asia. (4 marks)

iii. "Sri Lanka is a developing country. But there is a high social development in Sri Lanka than other South Asian countries".

Explain two factors that caused to create a good social development in Sri Lanka. (5 marks)

Education
கல்வி
අධ්‍යාපන

kalvi.lk

ONLINE CLASSES - 2025

May NEW ADMISSIONS

2ம் தவணை வகுப்புகள்

தரம் 6 முதல் O/L வரை

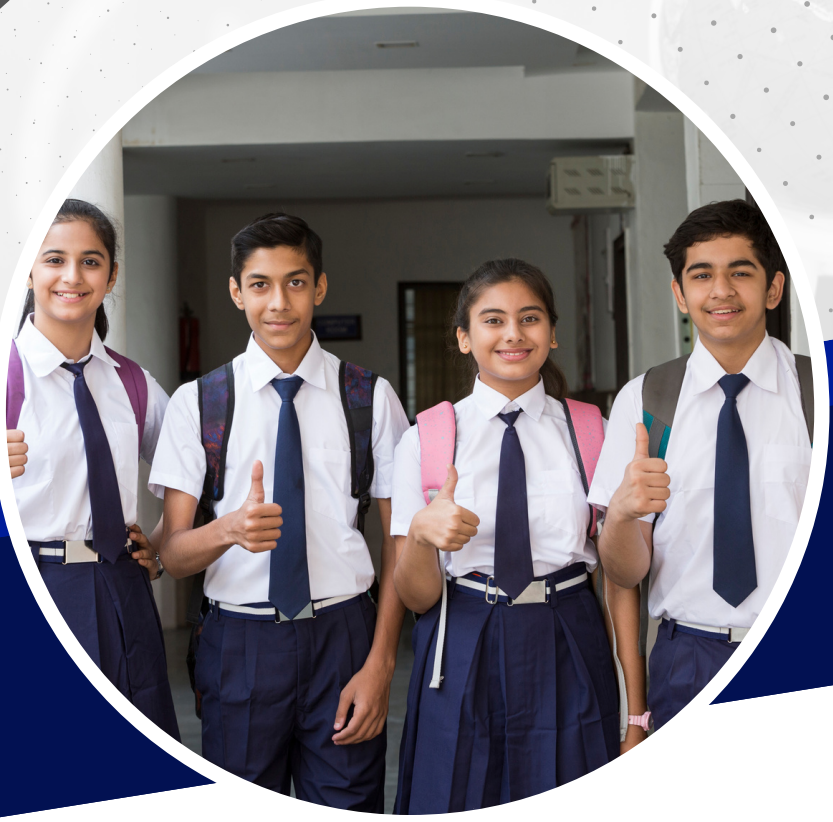

அனைத்து பாடங்களும் ஒரே கல்வி நிறுவனத்தின் கீழ் ...

இலங்கையின் எப்பாகத்திலிருந்தும் ZOOM APP மூலம் எமது வகுப்புகளில் இணைந்து கொள்ள முடியும்.

JOIN NOW

WWW.KALVI.LK

075 287 1457