පළාත් අධ්‍යාපන දෙපාර්තමේන්තුව - උතුරු මැද පළාත.
மாகாணக் கல்வித் திணைக்களம் - வட மத்திய மாகாணம்
DEPARTMENT OF EDUCATION – NORTH CENTRAL PROVINCE

ශ්‍රේණිය
7

Second Term Test - 2018

Geography

පාසලේ නම : .....

ඇතුළත්වීමේ අංකය : .....

Time : 2 hrs

Part I

- **Answer all the questions.**
- **Select correct answers from the brackets and fill in the blanks.**

01. Sri Lanka is separated from India by a narrow strip of sea known as the ..... strait (Malakka/ Palk/ Bering)

02. The line drawn horizontally on the middle of the globe is named the ..... (Greenwich/ Equator/ Tropic of Capricorn)

03. ..... is the largest ocean, among all the oceans (pacific/ Indian/ Atlantic)

04. ..... is a country located in the South America. (United States of America/ Brazil/ Norway)

- **If the following statements correct put (√) or wrong put (×) in the brackets.**

05. Showing the location of a country with reference to longitudes and latitudes is called the specific location. (.....)

06. The total area of the earth is $510km^2$ (.....)

07. Bays, Points, lagoons are physical features in the intermediate zone. (.....)

08. Sinharaja forest is a manmade cultural heritage (.....)

Education NCP - www.edncp.lk
Education අධ්‍යාපන

kalvi.lk

- **Match A with B appropriately**

	A		B
09.	Island in the Indian Ocean	a.	convectional
10.	Rain that occurs through the year	b.	central hills
11.	A main relief zone in Sri Lanka	c.	Monsoonal wind
12.	The periodical winds blowing into the country from the directions of South West and North East.	d.	Madagascar

- **Fill in the blanks using accurate answer**

13. The literacy rate in Sri Lanka is 92%. It is second only to ..... among the other South Asian countries.

14. The scene of ..... could be seen in land areas of 200m above sea level.

15. 71% of the surface of the Earth is covered by .....

16. The ownership of a limit of 12 nautical miles of the coastal states are known as .....

- **Underline the correct answer**

17. The pass located between Mathale- Kandy road is,

    i. Balana pass ii. Balakaduwa pass

    iii. Ella pass iv. Ginigath hena pass

18. Not a prominent feature that can be seen in the dry zone

    i. Heavy Rainfalls ii. High evaporation

    iii. High temperature iv. Severe drought

19. Respectively earth takes time for rotation and revolution are,

    i. 23 hrs, 365 days ii. 24 hrs, 365 days

    iii. 24 hrs, 367 days iv. 24 hrs, 366 days

Education NCP - www.edncp.lk
Education අධ්‍යාපන

kalvi.lk

20. Sri Lanka is located in,

i. Between tropic of Capricorn and Antarctic circle

ii. Between equator and tropic of Capricorn

iii. Between equator and tropic of cancer

iv. Between tropic of cancer and Antarctic circle (2x20=40)

Part II

- **First question is compulsory**
- **Including question no 01 answer all five questions.**

01.

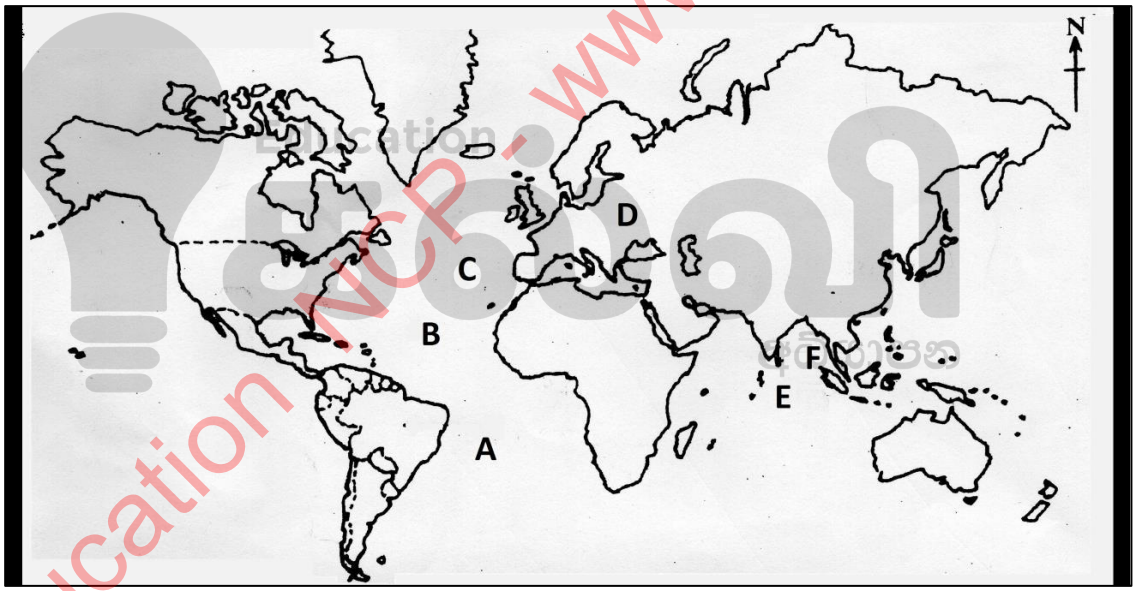

Answer question no 01 using a world map and the Sri Lankan Map.

i. What letter denotes Atlantic Ocean?

ii. What letter denotes Mediterranean Sea?

iii. What letter denotes Sumatra?

iv. What letter denotes Brazil?

v. What letter denotes Europe continent?

vi. What letter denotes Palk strait? (1x6= 06)

Education NCP - www.edncp.lk

kalvi.lk

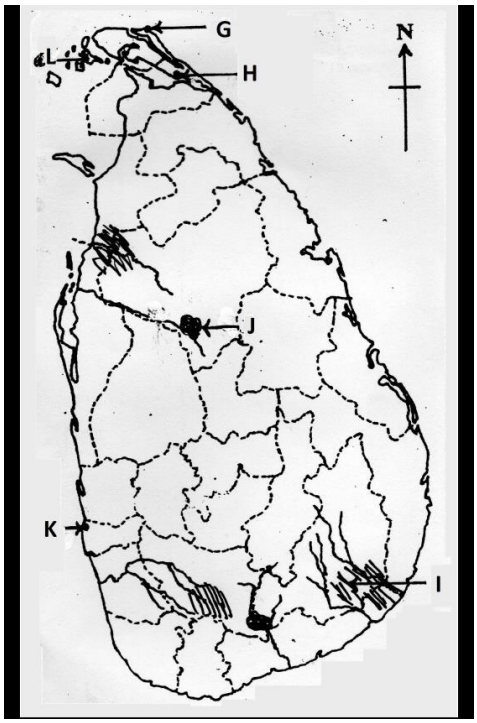

i. Which letter denotes paint of Pedro?
ii. Which letter denotes Colombo?
iii. Which letter denotes Yala resorvir?
iv. Which letter denotes Kala wewa?
v. Which letter denotes an elephant Pass?
vi. Which letter denotes Kytes?

(1x6=06)

02. i. Simply define rotation and revolution of the Earth. (2 marks)
ii. Name 04 main latitudinal lines. (4 marks)
iii. "Earth is not a mathematical globe" write 02 reasons to prove this statement. (6 marks)

03. I. What is relative location of the Earth? (2 marks)
II. Name 04 islands located in the Indian Ocean (4 marks)
III. Write down specific location of Sri Lanka. (6 marks)

04. i. Write down 3 relief zones of Sri Lanka. (3 marks)
ii. Write 03 physical features, selecting one of relief zones you like. (3 marks)
iii. Name 02 types of rain we gain in Sri Lanka and briefly explain one.(6 marks)

05. i. Name 02 ethnic groups in our country. (2 marks)
ii. Write 02 manmade and 02 Natural of Tangible heritage belongs Sri Lanka. (4 marks)
iii. Write 03 factors influence to social development of a county. (6 marks)

06. i. Write 02 factors which effected for the higher level of literacy of Sri Lanka (4 marks)
ii. Write 02 benefits that can be acquired to a country due to the expectancy. (4 marks)
iii. Write 03 facts to make ordinary people aware in increase in life expectancy. (6 marks)

07. i. Name 02 pleatues located in Central hills. (2 marks)
ii. Write 02 prominent features in the dry zone landscape. (4 marks)
iii. Write 03 prominent features in the wet zone landscape. (6 marks)

Education NCP - www.edncp.lk
Education අධ්‍යාපන

kalvi.lk

ONLINE CLASSES - 2025

May NEW ADMISSIONS

2ம் தவணை வகுப்புகள்

தரம் 6 முதல் O/L வரை

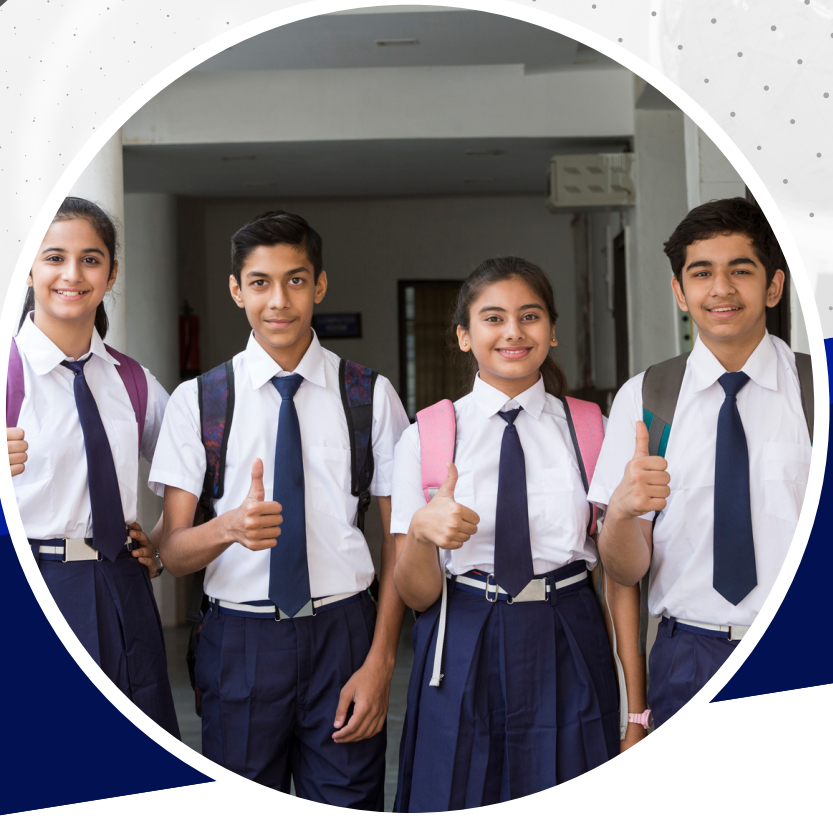

அனைத்து பாடங்களும் ஒரே கல்வி நிறுவனத்தின் கீழ் ...

இலங்கையின் எப்பாகத்திலிருந்தும் ZOOM APP மூலம் எமது வகுப்புகளில் இணைந்து கொள்ள முடியும்.

JOIN NOW

WWW.KALVI.LK

075 287 1457